-5 + 3

Assignment #1:

Adding positive and negative integers

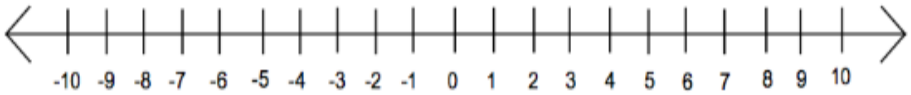

Number line:

Counters:

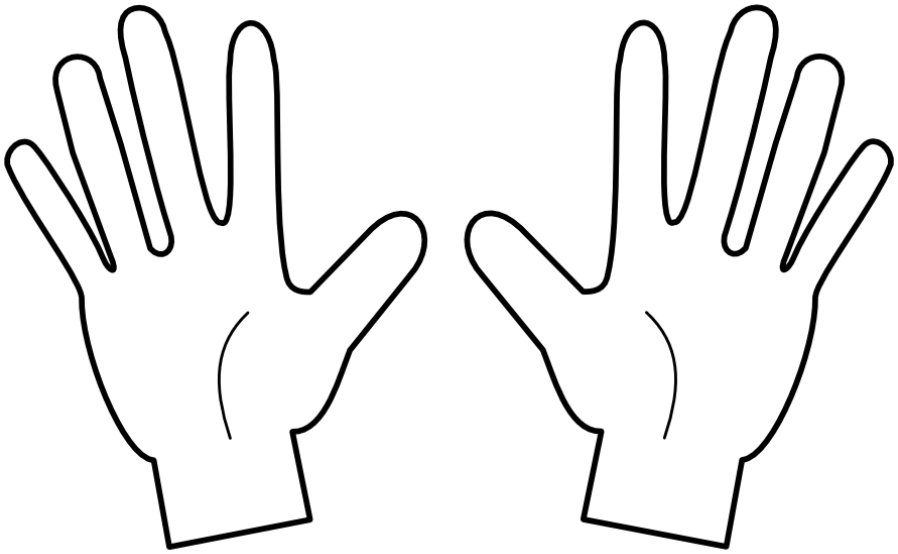

Fingers:

Explanation:

Verbal representations:

2 - 4

Assignment #1:

Adding positive and negative integers

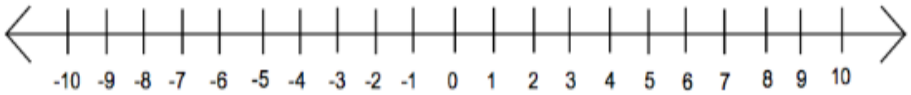

Number line:

Counters:

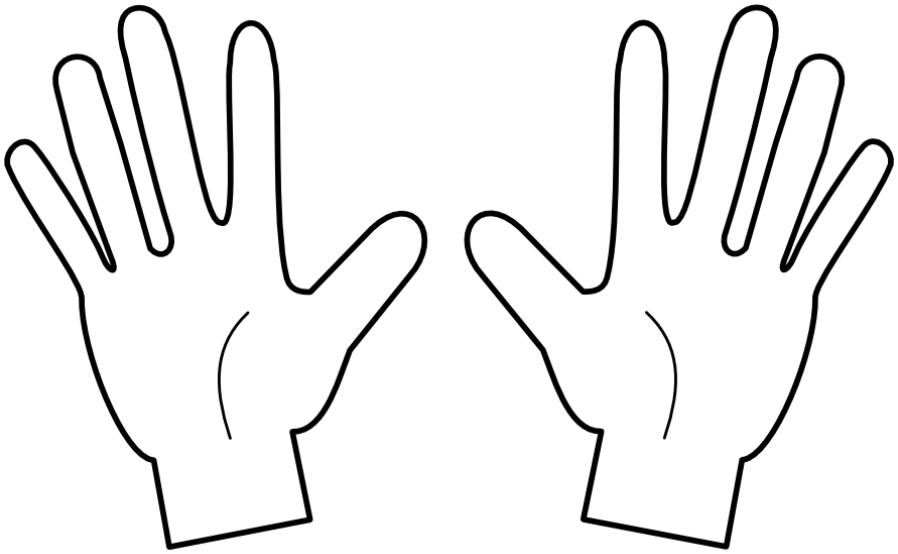

Fingers:

Explanation:

Verbal representations:

-3 + (-2)

Assignment #1:

Adding positive and negative integers

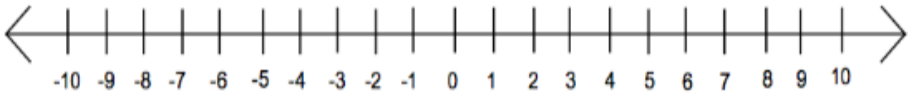

Number line:

Counters:

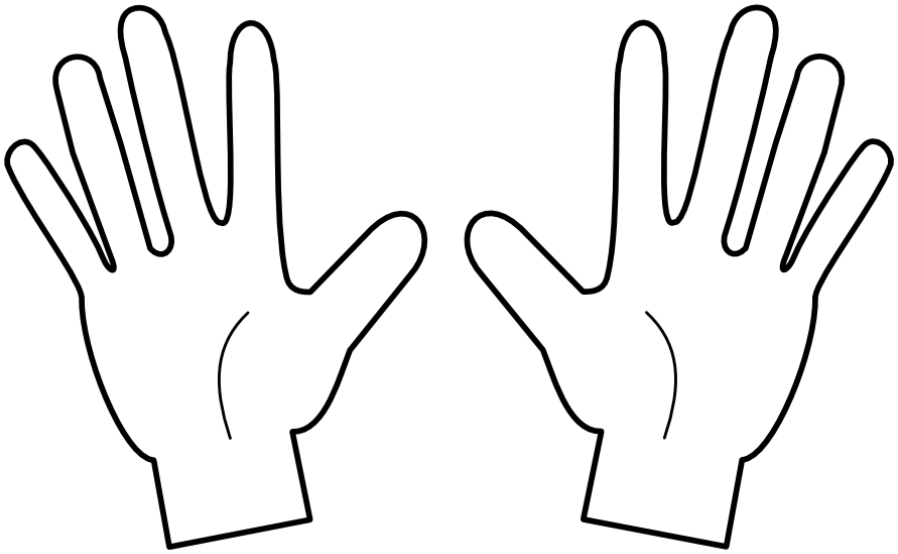

Fingers:

Explanation:

Verbal representations:

-3 - 4

Assignment #1:

Adding positive and negative integers

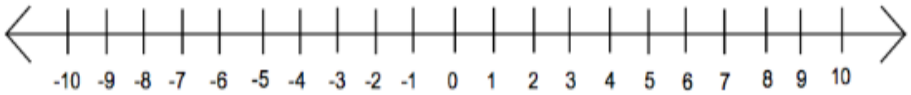

Number line:

Counters:

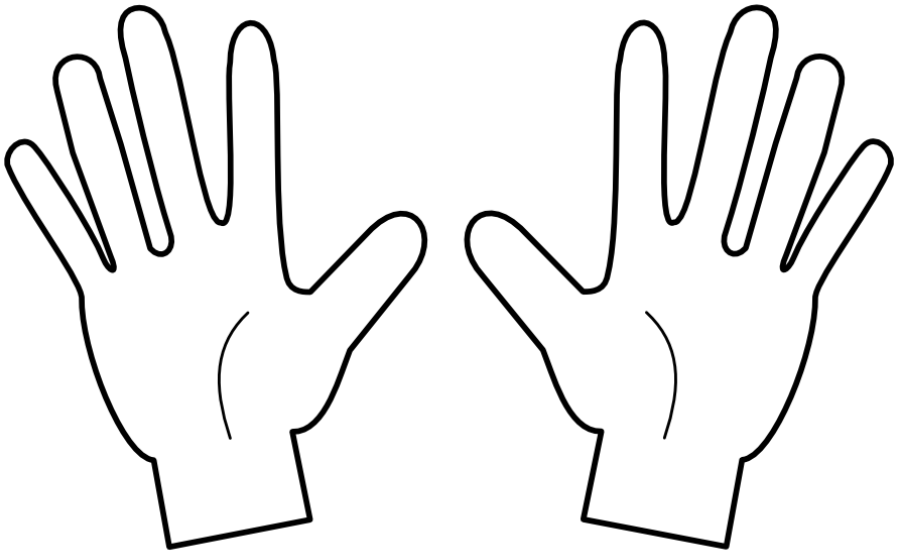

Fingers:

Explanation:

Verbal representations: