Find the missing value. $\square + 6 = -3$	Assignment #11: Integer addition and subtraction: find the missing value
Number line: 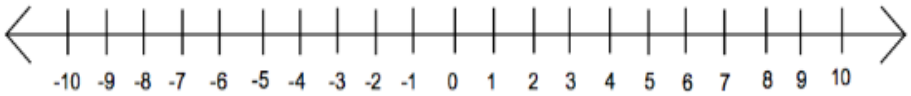 	Counters:
Explanation:	Verbal representations:

Find the missing value. $-8 - \square = 2$	Assignment #11: Integer addition and subtraction: find the missing value
Number line: 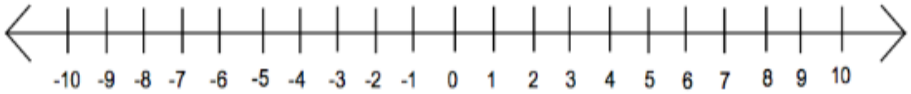 	Counters:
Explanation:	Verbal representations:

Find the missing value. $-4 = \square - 9$	Assignment #11: Integer addition and subtraction: find the missing value
Number line: 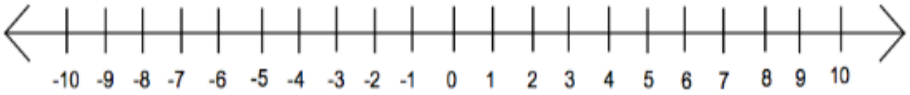 	Counters:

Explanation:	Verbal representations:

Find the missing value. $\square - 3 = -7$	Assignment #11: Integer addition and subtraction: find the missing value
Number line: 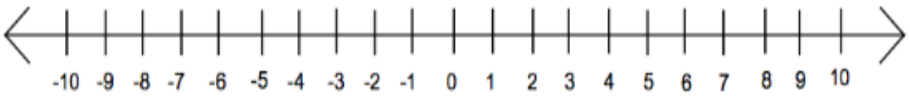 	Counters:

Explanation:	Verbal representations: