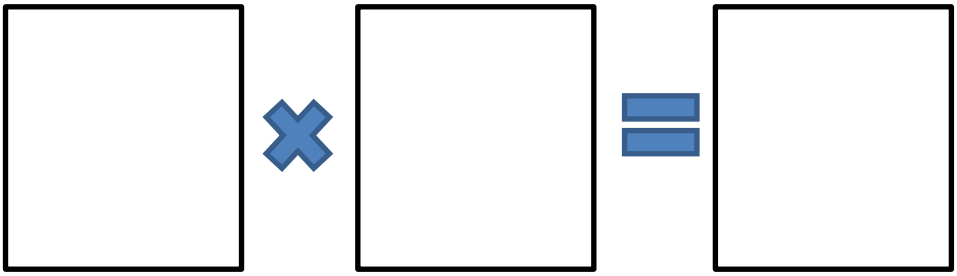

$$\frac{1}{2} \times \frac{5}{8}$$

Drawing:

Answer:

Explanation:

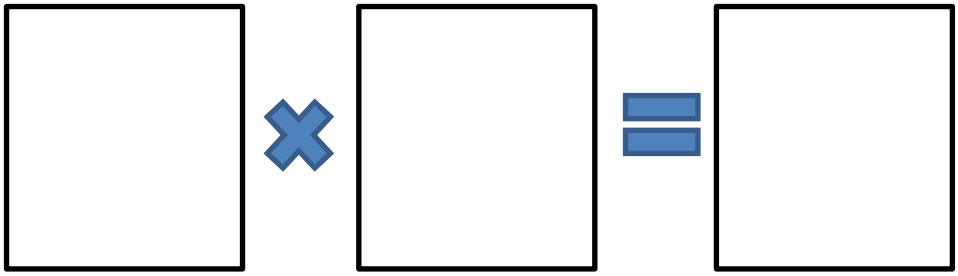

$$\frac{4}{9} \times \frac{2}{9}$$

Drawing:

Answer:

Explanation:

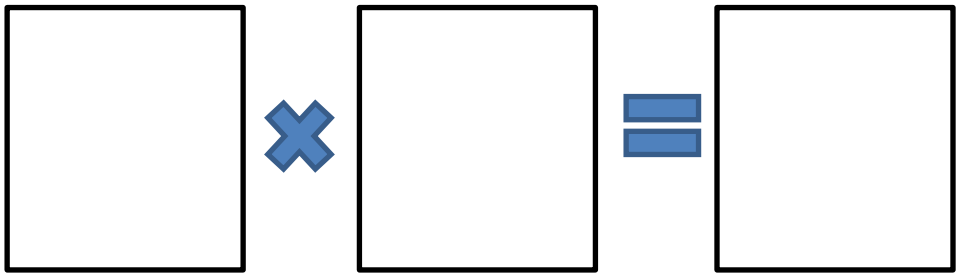

$$\frac{7}{8} \times \frac{8}{9}$$

Drawing:

Answer:

Explanation:

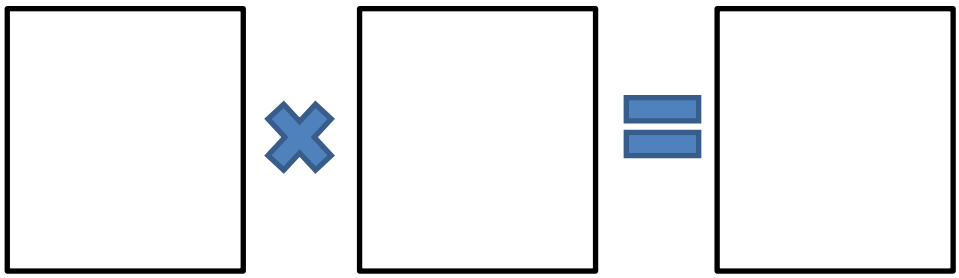

$$\frac{2}{3} \times \frac{3}{8}$$

Drawing:

Answer:

Explanation: